NAVN: _____

MATEMATIK HENTEDIKTAT

10'er venner

1	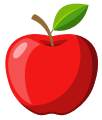	
2	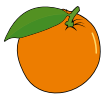	
3	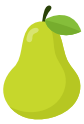	
4	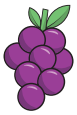	
5	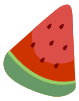	
6	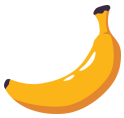	
7	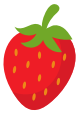	
8	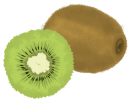	
9	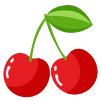	
10	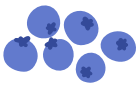	
11	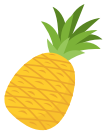	

@ACWeber

1

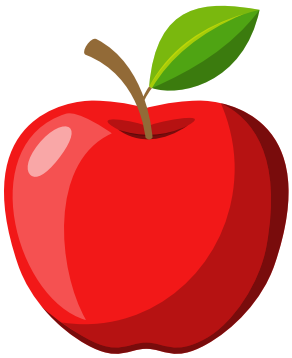

0 + 10 = 10

@ACWeber

2

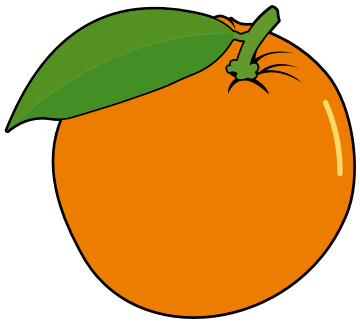

1 + 9 = 10

@ACWeber

3

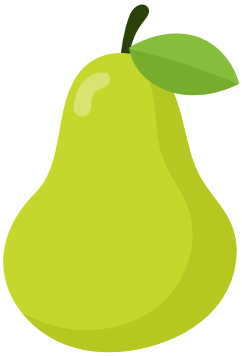

2 + 8 = 10

@ACWeber

4

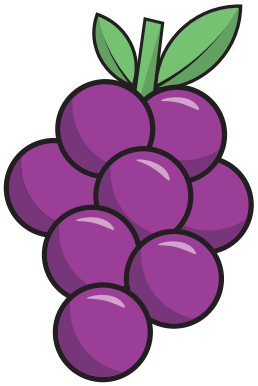

3 + 7 = 10

@ACWeber

5

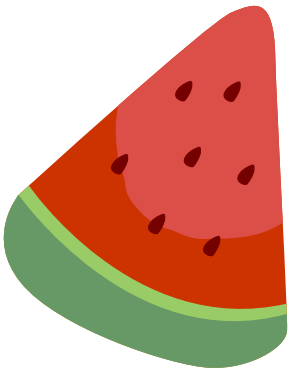

4 + 6 = 10

@ACWeber

6

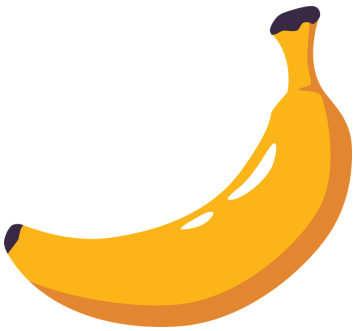

5 + 5 = 10

@ACWeber

7

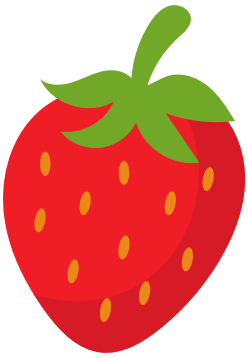

6 + 4 = 10

@ACWeber

8

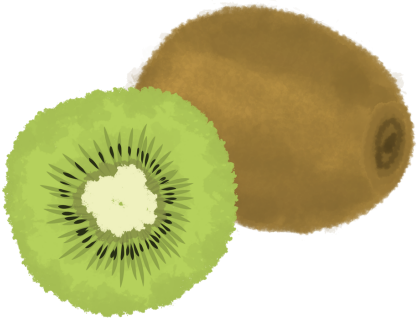

7 + 3 = 10

@ACWeber

9

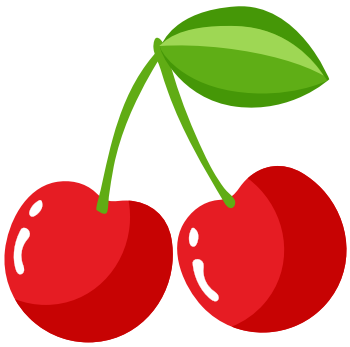

8 + 2 = 10

@ACWeber

10

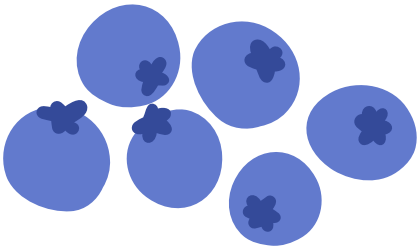

9 + 1 = 10

@ACWeber

11

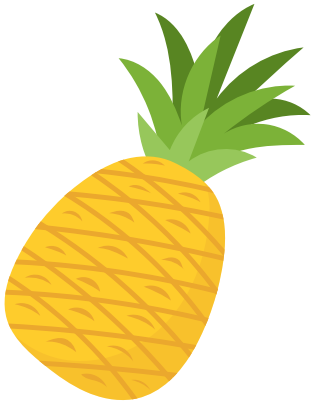

10 + 0 = 10

@ACWeber

Hentediktaten er inspireret af Maria Grove Christensens hentediktat med pluspar.

Find flere ideer på http://grovechristensen.dk